Name: _____

Fill in the missing addend to complete the number sentence.

1. 56 + ____ = 60

2. 48 + ____ = 50

3. 87 + ____ = 90

Complete the number line. Fill in the sum.

4.

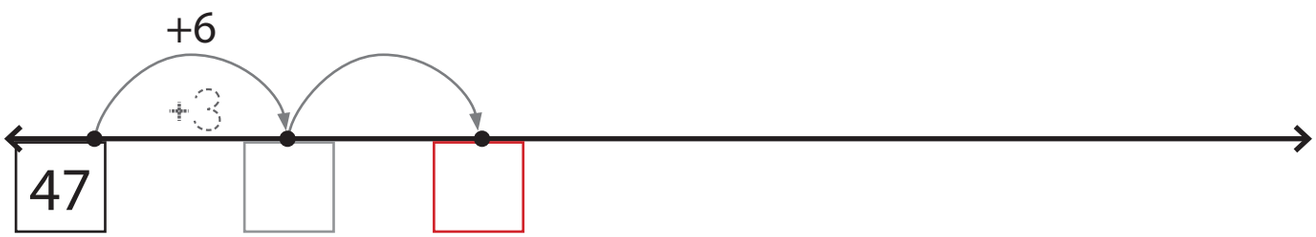

47 + 6 = ____

5.

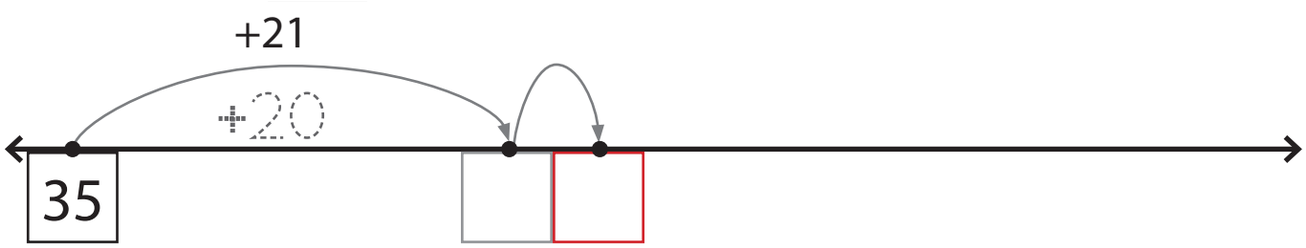

35 + 21 = ____

6.

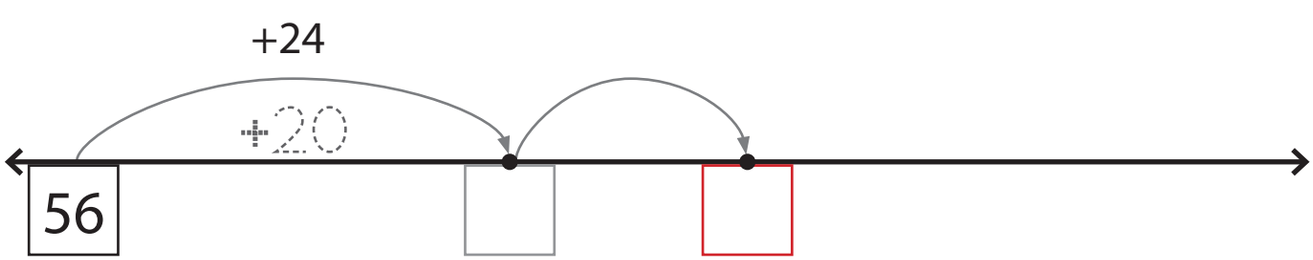

56 + 24 = ____

7.

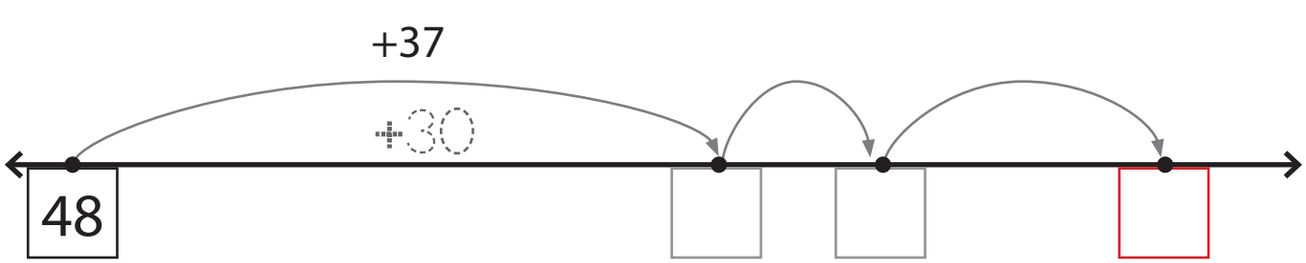

48 + 37 = ____

Name: _____

Add. Remember to start with the ones. Will we fill a new ten?
Circle the correct sign.

1.

✓ 5 6
× + 3 3

2.

✓ 4 8
× + 2 6

3.

✓ 6 7
× + 1 5

Reorder and add to find the sum.

4.

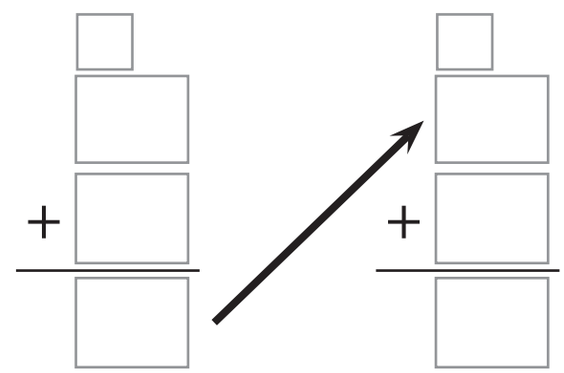

26 + 29 + 44

Reorder:

____ + ____ + ____

Write a number sentence and solve. Use a ☐ for the unknown number.

5.

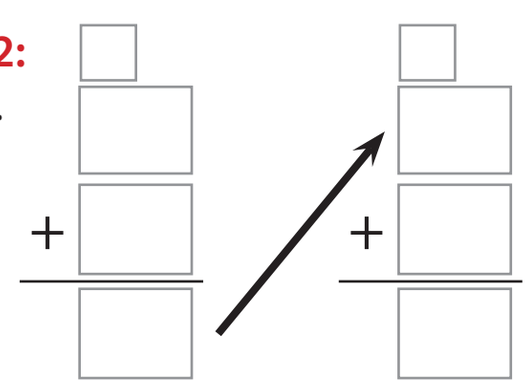

Karen collects animal stickers. She has 34 cat stickers, 19 dog stickers, and 26 wild animal stickers.

How many animal stickers does Karen have in all?

Karen has ____ animal stickers.

Step 1:
Write a number sentence.

_____

Step 2:
Solve.